8.2 Perimeters of Composite Figures

<u>composite figure</u> – a figure made up of 2 or more two-dimensional figures

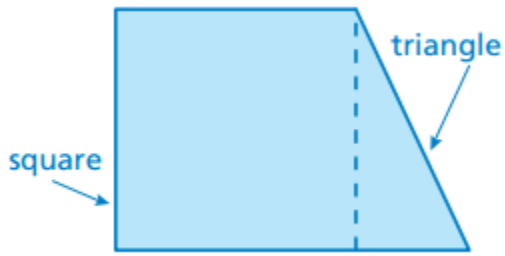

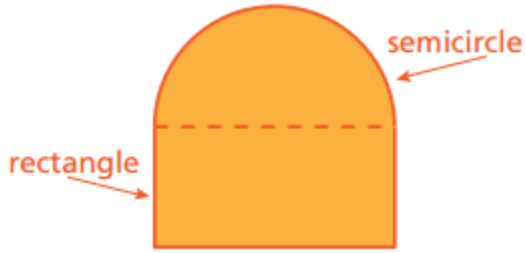

<u>Ex</u>: Find the perimeter of the composite figure.

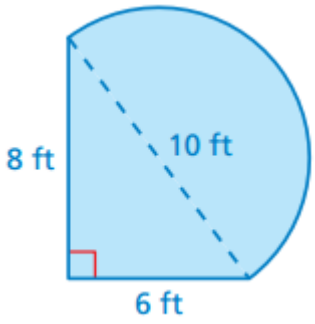

<u>Ex</u>: Find the perimeter of the running track.

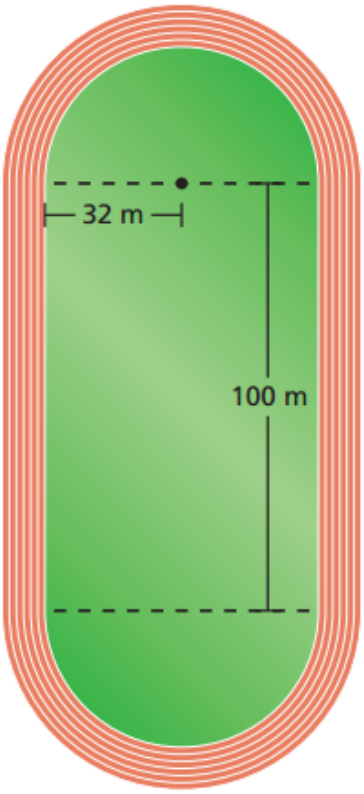

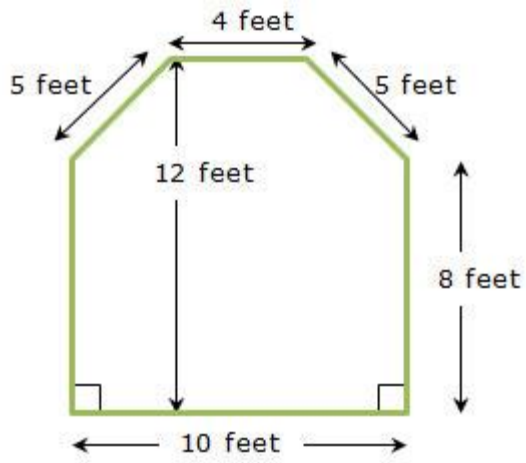

Ex: A farmer wants to fence a section of land. Fencing costs $25 per yard. How much will it cost to fence the pasture?

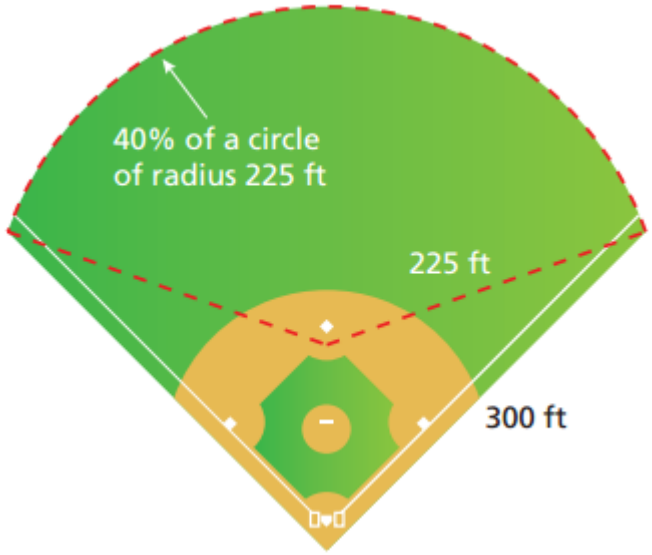

Ex: You walk around the perimeter of the baseball field at a rate of 5 feet per second. How long does it take you?